Professor Jennifer Balakrishnan, *jbala@bu.edu*

What is on today

1 Volume by slicing **1**

2 Volume by shells **4**

1 Volume by slicing

Briggs-Cochran-Gillett-Schulz §6.3 pp. 425 - 434

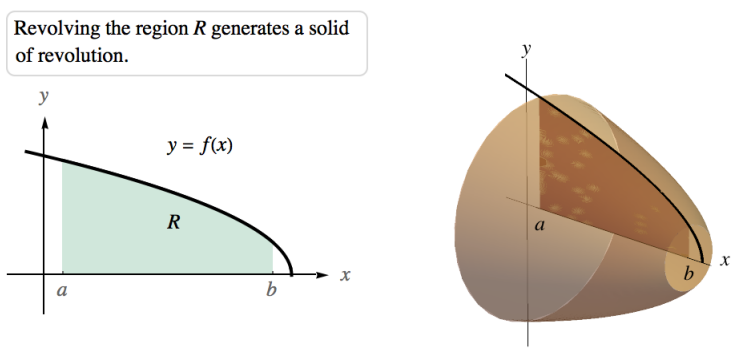

We consider a specific type of solid known as a **solid of revolution**. Suppose f is a continuous function with $f(x) \geq 0$ on $[a, b]$. Let R be the region bounded by the graph of f, the x-axis, the the lines $x = a$ and $x = b$. Now rotate R around the x-axis. As R revolves once about the x-axis, it sweeps out a 3-dimensional solid of revolution.

We find the volume of this solid using the general slicing method. Here the cross-sectional area function has a special form since all cross-sections perpendicular to the x-axis are circular disks with radius $f(x)$. Thus the area of a cross-section is

$$A(x) = \pi(f(x))^2.$$

Here we summarize what just happened, which we call the disk method:

Disk method about the x-axis
Let f be continuous with $f(x) \geq 0$ on $[a, b]$. If the region R bounded by the graph of f, the x-axis, and the lines $x = a$ and $x = b$ is revolved about the x-axis, the volume of the resulting solid of revolution is

$$V = \int_a^b \pi(f(x))^2 dx.$$

Example 1

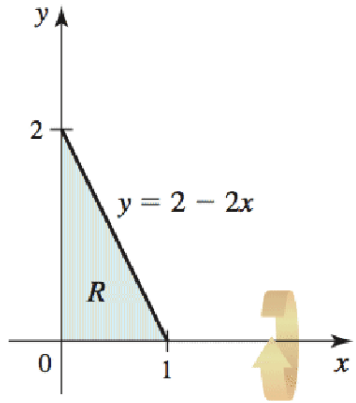

(§6.3 Ex. 18)**.** *Let R be the region bounded by the curves $y = 2-2x, y = 0, x = 0$. Use the disk method to find the volume of the solid generated when R is revolved about the x-axis. (What shape is this? Can you match this with a volume formula that you know?)*

Example 2. *In the problem above, what if we instead considered the region R bounded by the curves $y = 2 - 2x, y = 1, x = 0$: could we find the volume of the solid generated when R is revolved about the x-axis?*

A slight variation on the disk method enables us to compute the volume of more exotic solids of revolution. Suppose R is the region bounded by the graphs of f and g between $x = a$ and $x = b$, where $f(x) \geq g(x) \geq 0$. If R is revolved about the x-axis to create a solid of revolution, the solid generally has a hole through it.

Here a cross-section through the solid perpendicular to the x-axis is a circular washer with an outer radius of $R = f(x)$ and an inner radius of $r = g(x)$, where $a \leq x \leq b$. The area of the cross section is the area of the entire disk minus the area of the hole, or

$$A(x) = \pi(R^2 - r^2) = \pi((f(x))^2 - (g(x))^2).$$

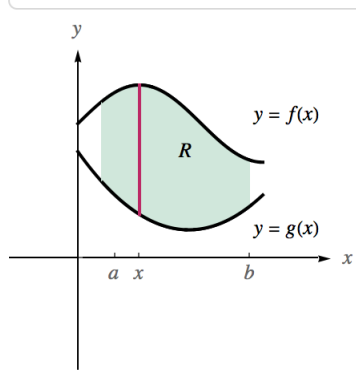

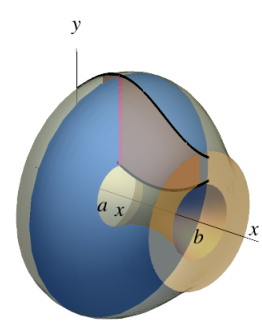

Revolving region R around the x-axis produces a solid with a hole.

This gives the washer method:

Washer method about the x-axis
Let f and g be continuous functions with $f(x) \geq g(x) \geq 0$ on $[a, b]$. Let R be the region bounded by $y = f(x), y = g(x)$, and the lines $x = a$ and $x = b$. When R is revolved about the x-axis, the volume of the resulting solid of revolution is

$$V = \int_a^b \pi((f(x))^2 - (g(x))^2)dx.$$

Note that when $g(x) = 0$ in the washer method, the result is the disk method!

One can also revolve solids about the y-axis, and the resulting formulas for volume are as follows:

Disk and washer methods about the y-axis
Let p and q be continuous functions with $p(y) \geq q(y) \geq 0$ on $[c, d]$. Let R be the region bounded by $x = p(y), x = q(y)$, and the lines $y = c$ and $y = d$. When R is revolved about the y-axis, the volume of the resulting solid of revolution is given by

$$V = \int_c^d \pi((p(y))^2 - (q(y))^2)dy.$$

If $q(y) = 0$, the disk method results:

$$V = \int_c^d \pi(p(y))^2 dy.$$

Example 3 (§6.3 Ex. 37)**.** *Consider the region bounded by $y = \sqrt{x}, y = 0, x = 4$ revolved about the y-axis. Find the volume of the solid of revolution.*

Example 4 (§6.3 Ex. 42)**.** *Consider the region bounded by $y = e^{-x}, y = e^x, x = 0$, and $x = \ln 4$ revolved about the x-axis. Find the volume of the solid of revolution.*

2 Volume by shells

Briggs-Cochran-Gillett-Schulz §6.4 pp. 439 - 443

One can solve many challenging problems using the disk/washer method. There are, however, some volume problems that are difficult to solve with this method. For this reason, we also consider the shell method, which computes volumes via cylindrical shells.

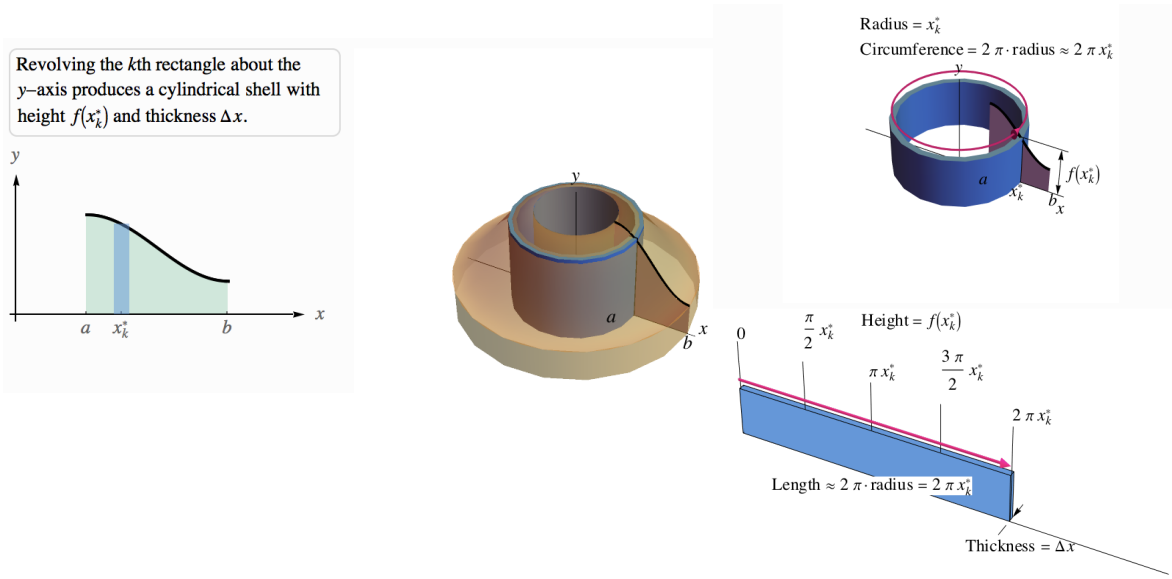

Let R be a region bounded by the graph of f, the x-axis, and the lines $x = a$ and $x = b$. When R is revolved about the y-axis, a solid of revolution is formed. The idea is to compute the volume by computing the sum of volumes of thin cylindrical shells. In the figure below, you can imagine each cylindrical shell being unwrapped, giving a thin rectangular slab.

The approximate length of the slab is the circumference of a circle with radius x_k^*, which is $2\pi x_k^*$. The height of the slab is the height of the original rectangle $f(x_k^*)$ and its thickness is Δx. Therefore, the volume of the kth shell is approximately $2\pi x_k^* f(x_k^*)\Delta x$.

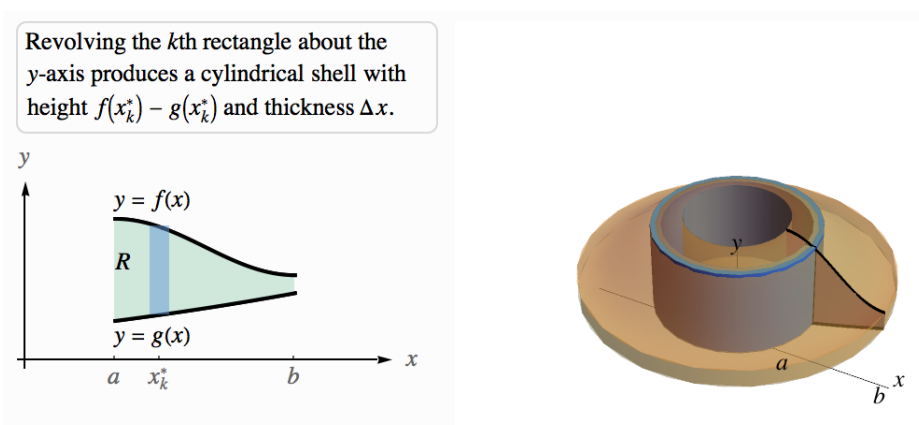

If the region R is bounded by two curves, $y = f(x)$ and $y = g(x)$, where $f(x) \geq g(x)$ on $[a, b]$, we have that the volume of the kth shell is approximately $2\pi x_k^*(f(x_k^*) - g(x_k^*))\Delta x$.

Summing over all of the shells and taking the limit as $\Delta x \to 0$ gives the following formula:

Volume by the shell method
Let f and g be continuous functions with $f(x) \geq g(x)$ on $[a, b]$. If R is the region bounded by the curves $y = f(x)$ and $y = g(x)$ between the lines $x = a$ and $x = b$, the volume of the solid generated when R is revolved about the y-axis is

$$V = \int_a^b 2\pi x(f(x) - g(x))dx.$$

Example 5

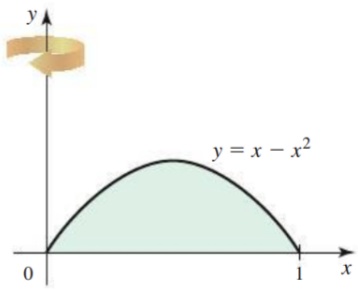

(§6.4 Ex. 9)**.** *Let R be the region bounded by the curves $y = x - x^2$ and $y = 0$. Use the shell method to find the volume of the solid generated when R is revolved about the y-axis.*

Example 6

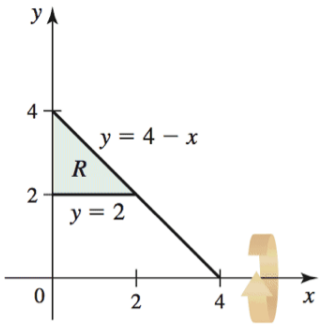

(§6.4 Ex. 15)**.** *Let R be the region bounded by the curves $y = 4 - x, y = 2$, and $x = 0$. Use the shell method to find the volume of the solid generated when R is revolved about the x-axis.*