Predator-prey versus mass-spring

Example. The predator-prey system, a 2D first-order autonomous system,

$$\frac{dR}{dt} = aR - bRF$$
$$\frac{dF}{dt} = -cF + dRF.$$

Example. The mass-spring system, a second-order autonomous equation,

$$m\frac{d^2y}{dt^2} + ky = 0.$$

Although they seem quite different, they have more in common than one might think. In particular, the mass-spring system can also be written as a first-order system by introducing the "new" variable v (which is just dy/dt). We get

In what ways is the mass-spring system similar to the predator-prey system?

An initial condition for the predator-prey system is a pair (R_0, F_0) of population values.

An initial condition for the mass-spring system is also a pair (y_0, v_0). The first number indicates the initial displacement and the second number indicates the initial velocity.

Since the mass-spring system can be expressed as a system, all of the terms that we discussed for the predator-prey system apply to the mass-spring system as well (equilibrium solutions, component graphs, phase plane, solution curve, phase portrait, ...).

One way that the two systems differ is by the fact that we can find formulas for the solutions of the mass-spring system but not for the predator-prey system.

For example, consider the special case of the mass-spring system where $k = m$. We get

$$\frac{d^2y}{dt^2} = -y,$$

and we can guess some solutions to this equation:

The equivalent system

$$\begin{aligned} \frac{dy}{dt} &= v \\ \frac{dv}{dt} &= -y \end{aligned}$$

has one $(y(t), v(t))$ pair of solutions for each solution to the second-order equation:

What are the initial conditions for these solutions?

The vector field of an autonomous system

We get a better geometric understanding of the solutions of a first-order system of differential equations if we rewrite the system as a vector equation that applies to a vector-valued function.

Consider the system

$$\frac{dx}{dt} = f(x, y)$$
$$\frac{dy}{dt} = g(x, y)$$

with independent variable t and dependent variables x and y. We use the right-hand side of this system to form a vector field

$$\mathbf{F}\begin{pmatrix} x \\ y \end{pmatrix} = \begin{pmatrix} f(x, y) \\ g(x, y) \end{pmatrix}$$

in the xy-plane. We also use $x(t)$ and $y(t)$ to form a vector-valued function

$$\mathbf{Y}(t) = \begin{pmatrix} x(t) \\ y(t) \end{pmatrix}.$$

Then the (scalar) system of differential equations can be rewritten as one vector differential equation

$$\frac{d\mathbf{Y}}{dt} = \mathbf{F}(\mathbf{Y}).$$

Example 1. Let's consider the simple mass-spring system with $k = m$, but this time we'll write it using the variables x and y to be consistent with the `HPGSystemSolver` notation:

Now let's rewrite this system in vector notation:

Consider one of the solutions that we guessed earlier (translated into the xy-notation):

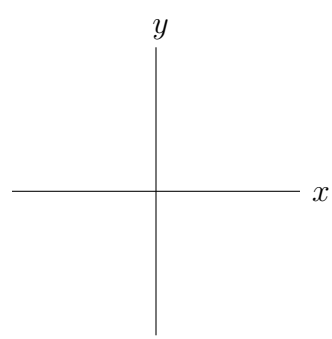

Now for the geometric interpretation of $\dfrac{d\mathbf{Y}}{dt} = \mathbf{F}(\mathbf{Y})$, where

$$\mathbf{F}(\mathbf{Y}) = \mathbf{F}\begin{pmatrix} x \\ y \end{pmatrix} = \begin{pmatrix} y \\ -x \end{pmatrix}.$$

We use `HPGSystemSolver` to help visualize the vector field and the solutions.

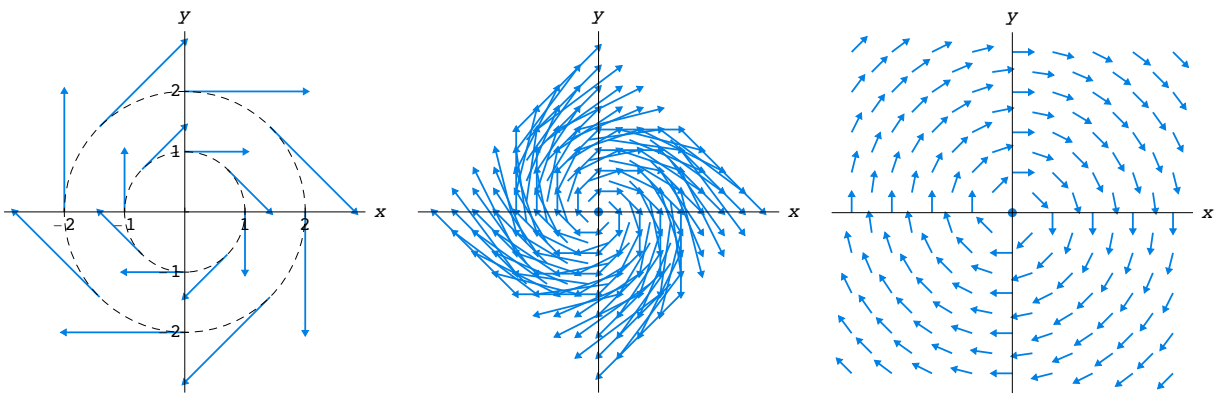

Summary for the simple mass-spring system:

Example 2.

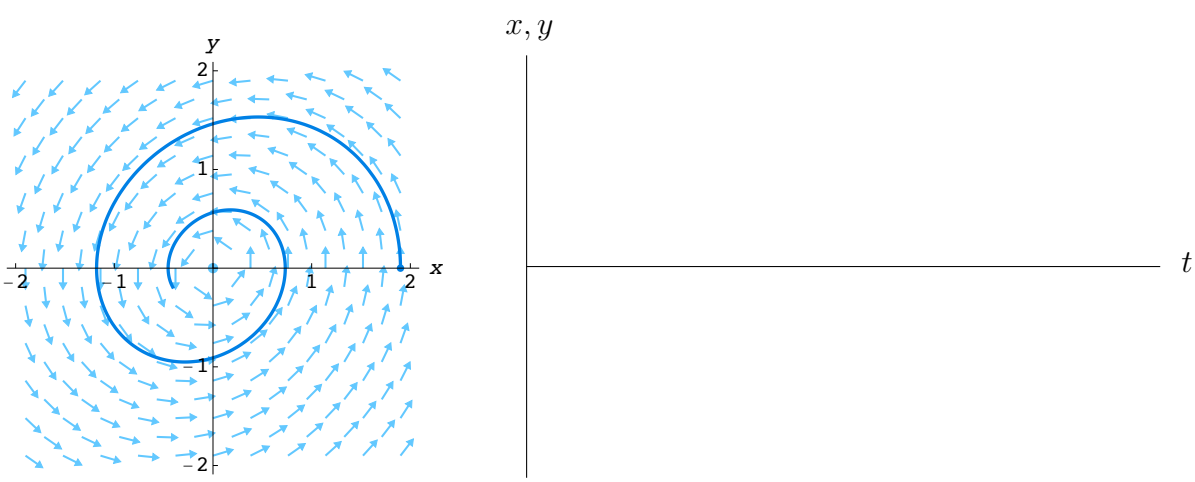

Consider the system

$$\frac{dx}{dt} = -y$$
$$\frac{dy}{dt} = x - 0.3y.$$

The vector field associated with this system is

$$\mathbf{F}(\mathbf{Y}) = \mathbf{F}\begin{pmatrix} x \\ y \end{pmatrix} = \begin{pmatrix} -y \\ x - 0.3y \end{pmatrix}.$$

Consider the following 8 first-order systems:

1. $\dfrac{dx}{dt} = -x$, $\dfrac{dy}{dt} = y^2 - 1$
2. $\dfrac{dx}{dt} = -2x$, $\dfrac{dy}{dt} = -y$
3. $\dfrac{dx}{dt} = -x - 2y$, $\dfrac{dy}{dt} = y$
4. $\dfrac{dx}{dt} = 1 - y$, $\dfrac{dy}{dt} = 1 + x$
5. $\dfrac{dx}{dt} = x$, $\dfrac{dy}{dt} = 2x - y$
6. $\dfrac{dx}{dt} = y - 1$, $\dfrac{dy}{dt} = -1 - x$
7. $\dfrac{dx}{dt} = -x$, $\dfrac{dy}{dt} = -2y$
8. $\dfrac{dx}{dt} = x^2 - 1$, $\dfrac{dy}{dt} = -y$

Four of the associated direction fields are shown below. Pair the direction fields with their associated systems. Provide a brief justification for your choice.

Direction Field A

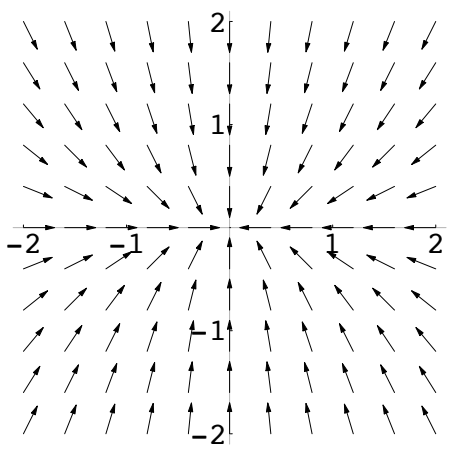

Direction Field B

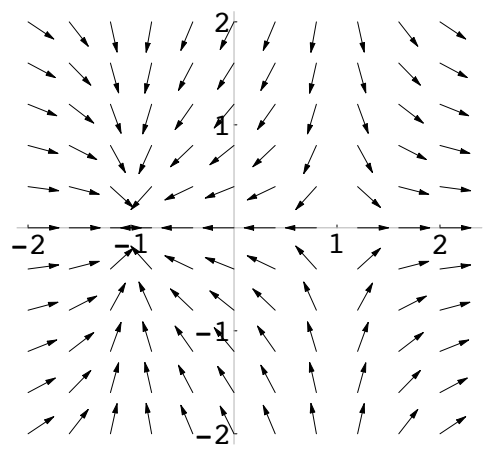

Direction Field C

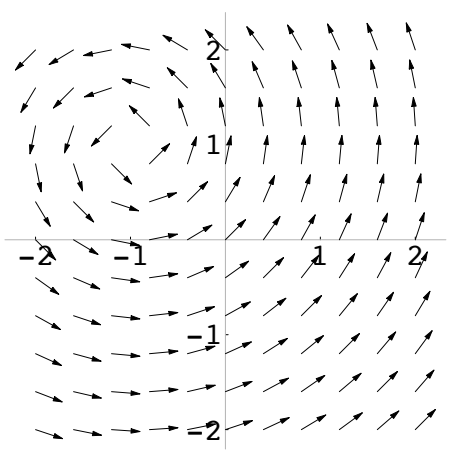

Direction Field D

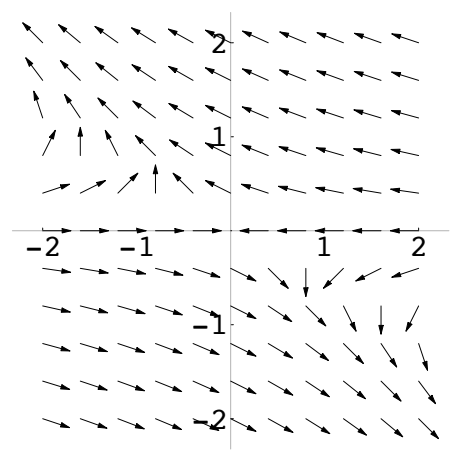